Bounded Areas
Student Activity

Name _____

Class _____

The goal of this activity is to practice and discuss the applications of finding the area bounded by a curve and the x-axis. Further investigation will be made with similar applications of finding the area bounded by two curves. Ultimately, you will try to make a connection with how to understand these topics in both IB Mathematics and AP Calculus courses and on their final assessments.

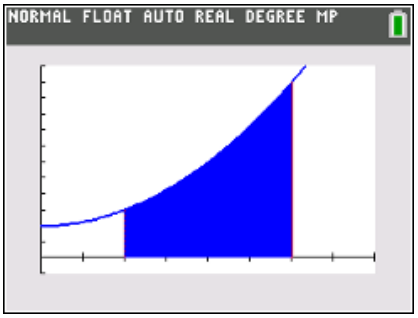

Below, the function $f(x) = x^2 + 2$ is shown. You will answer the following questions to refresh your skills on left-hand rectangle, right-hand rectangle, midpoint rectangle, and trapezoidal Riemann Sums given the bounded area between $f(x)$, the x-axis, and the vertical lines x = 1 and x = 3. For the remainder of this activity, we will call this bounded area $A(x)$.

This is a visual of the bounded area, $A(x)$.

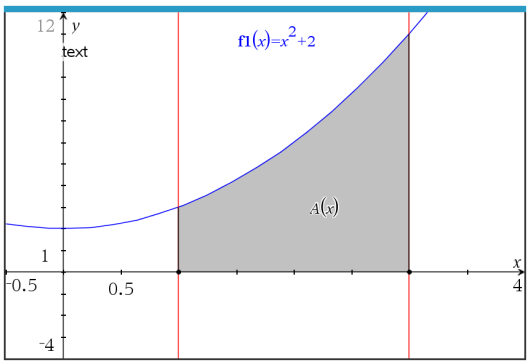

1.

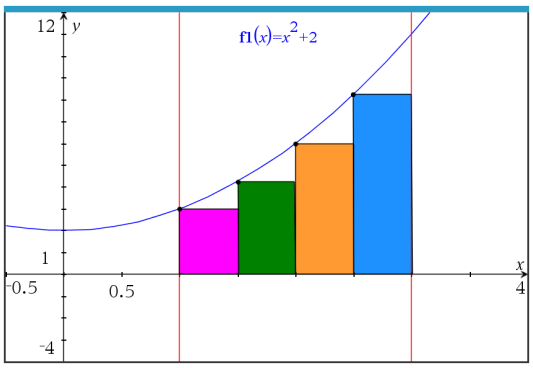

Using the four left-endpoint rectangles provided below, find their sum total area between the curve and the x-axis. State if this is an underestimate or overestimate of the bounded area A(x). Explain your reasoning.

©2021 Texas Instruments Incorporated

2.

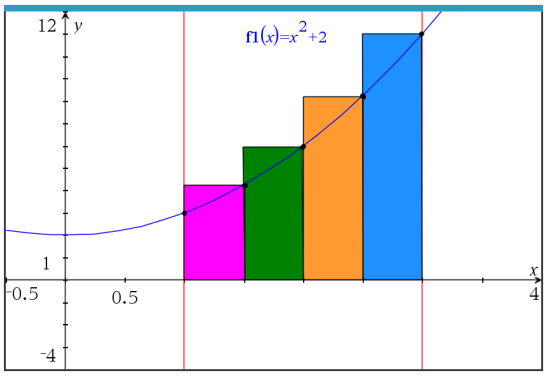

Using the four right-endpoint rectangles provided below, find their sum total area between the curve and the x-axis. State if this is an underestimate or overestimate of the bounded area $A(x)$. Explain your reasoning.

3.

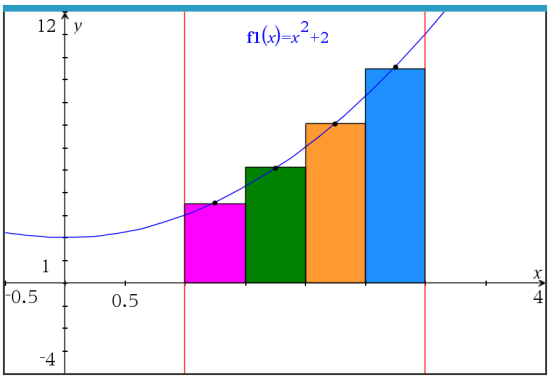

Using the four midpoint rectangles provided below, find their sum total area between the curve and the x-axis. State if this is an underestimate or overestimate of the bounded area $A(x)$. Explain your reasoning.

4.

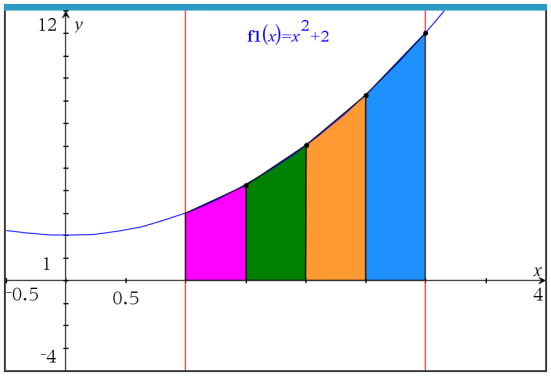

Using the four trapezoids provided below, find their sum total area between the curve and the x-axis. State if this is an underestimate or overestimate of the bounded area $A(x)$. Explain your reasoning.

5. Looking back on the last four questions 1 – 4, state which you think is the most accurate for the area, $A(x)$. Explain your reasoning.

6. With your classmates, explain how we can use integration to find the exact bounded area.

7. Use your handheld to find the exact area by graphing *f(x)* and by calculating the integral. Explain why the answers are or are not the same.

Extension

Discuss with one another what would happen if:

8. The function was $f(x) = -x^2 + 2$ instead;

9. The number of rectangles/trapezoids doubled;

10. The function was $f(x) = -x^2 - 2$;

11. The x-axis and vertical lines were no longer the boundaries, but a second function, $g(x) = -x^2 + 4$, was. Describe how you would find this area.

©2021 Texas Instruments Incorporated

Application

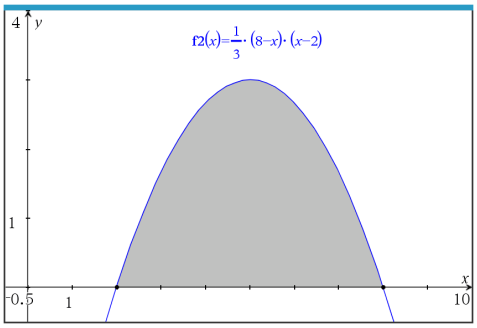

A couple building a house want to make a statement with their front door. They are considering multiple shapes for the entrance. They find the standard rectangular doorway to be boring. One shape that piqued their interest was an arch. The door is the shaded region modeled by the function $f(x) = \frac{1}{3}(8 - x)(x - 2)$, bounded by the x-axis and $f(x)$. It is shown below.

(a) Write down an integral for the shaded region.

(b) Find the area of this shaded region.

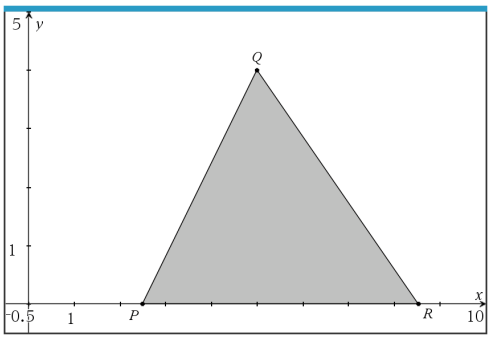

The couple have always been fascinated by triangles. Below is the rendering of how a triangular entrance would look. The three vertices are given as P(0, 2.5), Q(5, 4), and R(c, 0).

(c) Find the value of c, the x-coordinate of R, such that the area of the triangle is equal to the area of the region found in part (b).